Name: _____

Symmetrical Designs Practice Sheet

1. Practice drawing half of a tree to find your best symmetrical tree design
2.

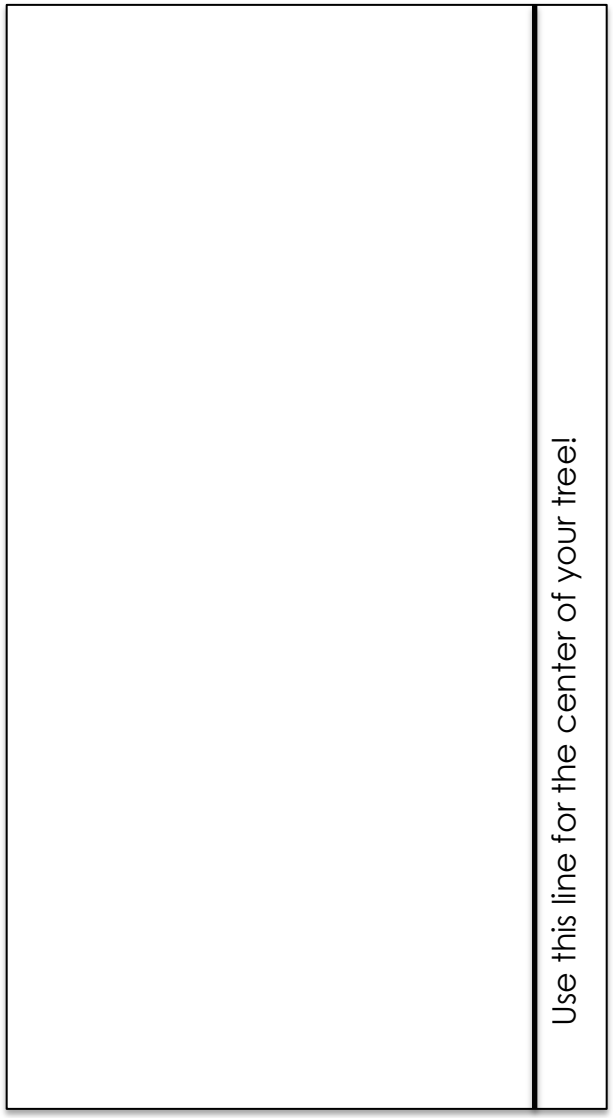

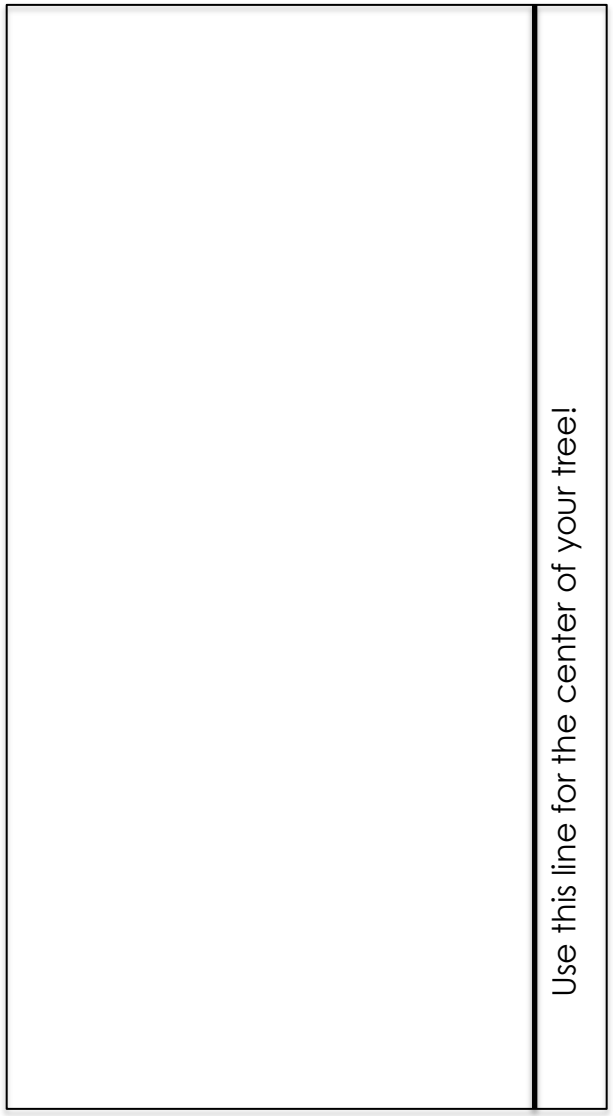

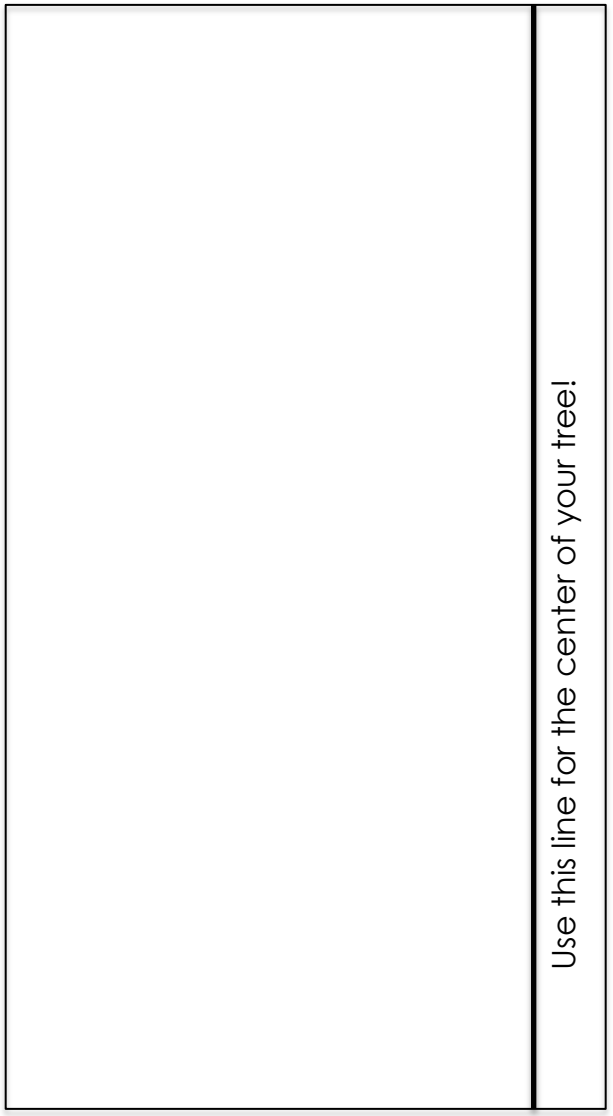

Color the **positive space** or the space that would be your paper design